**QUESTION 8 (15 marks)**

**All dimensions are in millimetres.**

(a)

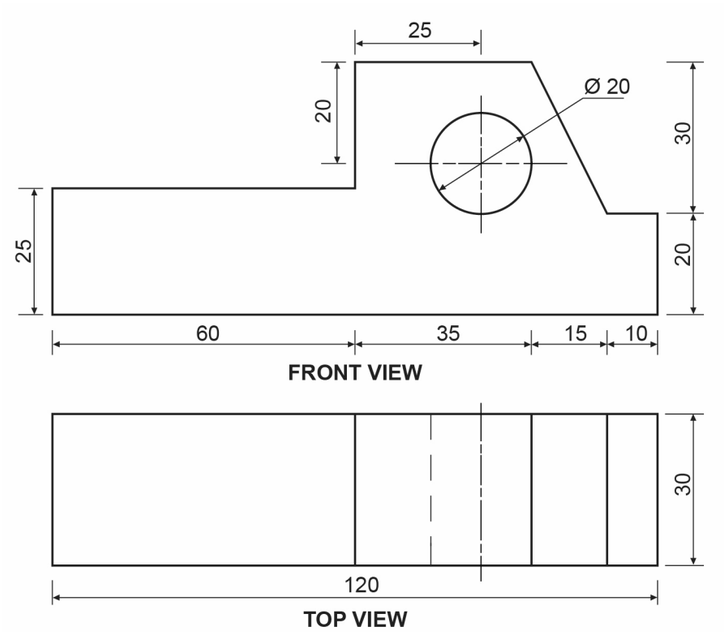

**Figure 5**

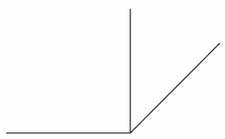

**Figure 5** shows the orthographic drawing of a toy lorry. On the oblique axes given, draw a full-size oblique drawing of the toy lorry. [7]

INDEX NUMBER: ……

(b)

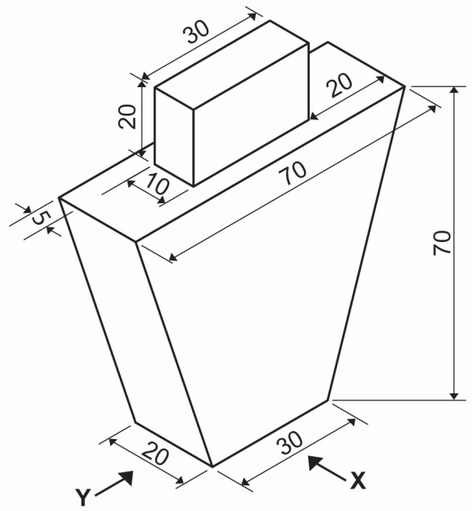

**Figure 6**

**Front View**

**Figure 6** shows a three-dimensional perfume bottle in isometric projection. In the space provided, draw:

(i) A front view in the direction of Arrow X.

(ii) A side view in the direction of Arrow Y. [8]

**Side View**

| |
|---|
| E |
| TL |
| QC |
| CE |